# Adding and Subtracting 100

## Worksheets

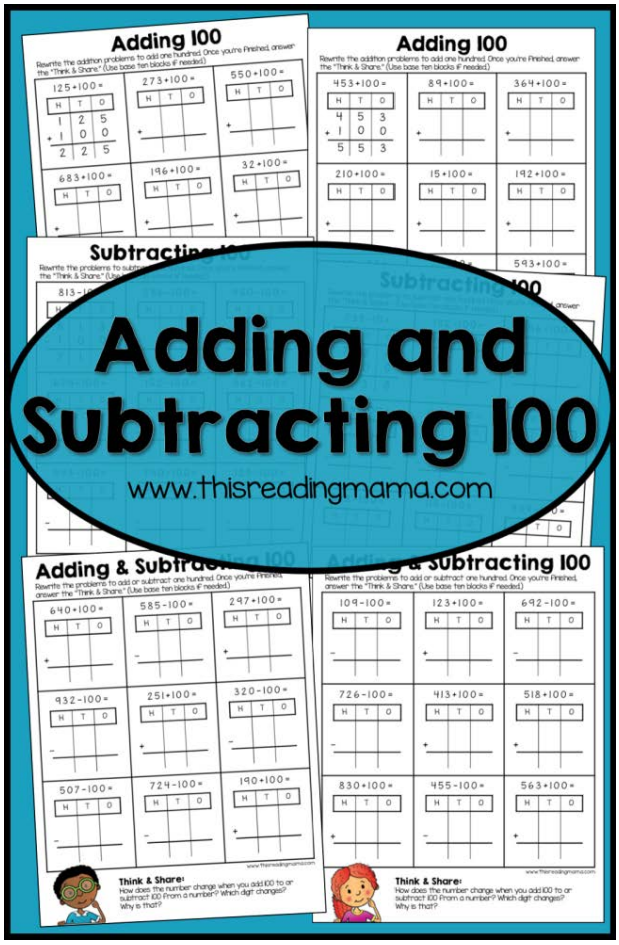


Use these FREE & NO PREP worksheets to help your learners understand the concept of adding 100 to and subtracting 100 from a number.

If your learners still struggle a bit, be sure to integrate base ten blocks so they can manipulate and visualize the concept.

**When sharing this freebie with others, please point them to my blog post, which is HERE. Thank you!**

**Terms of Use:** This free printable pack was created for you to use at home with your child(ren) or with multiple children in a classroom/ tutoring setting. Please **do not** sell, host, reproduce, giveaway, or store on any other site (including a blog, Facebook, 4Shared, Dropbox, Amazon Inspire, etc.). Thank you!

# You'll Also Like...

Click on the images to find more freebies!

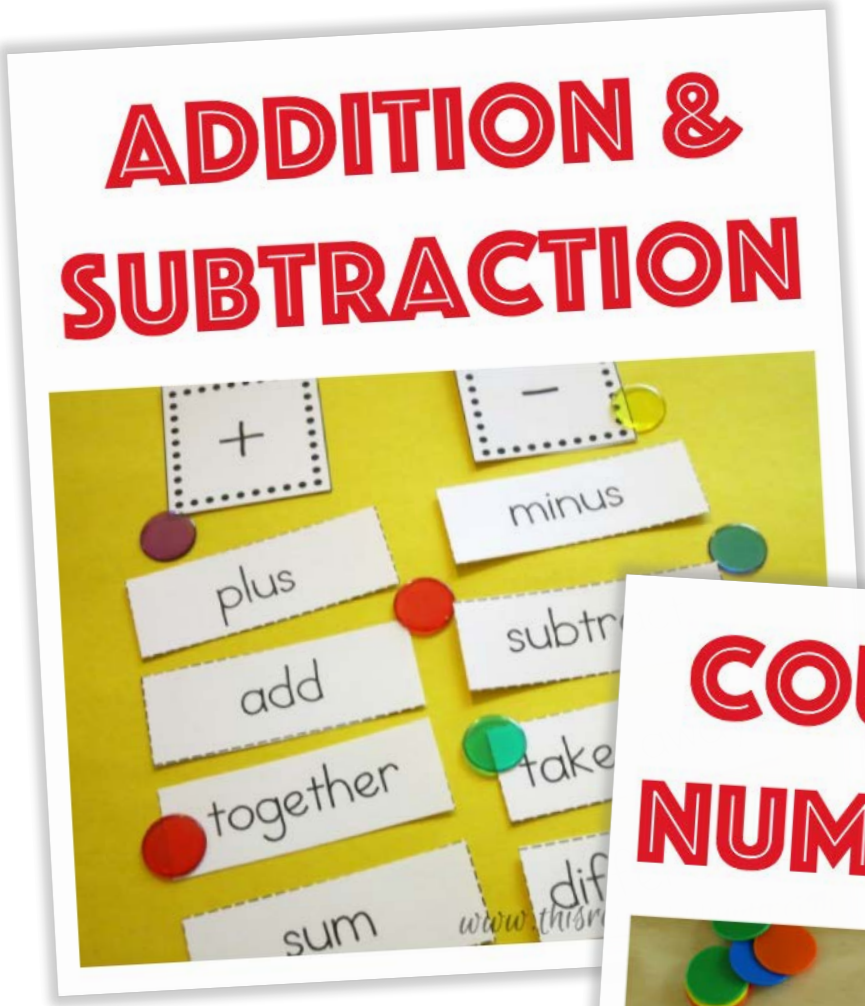


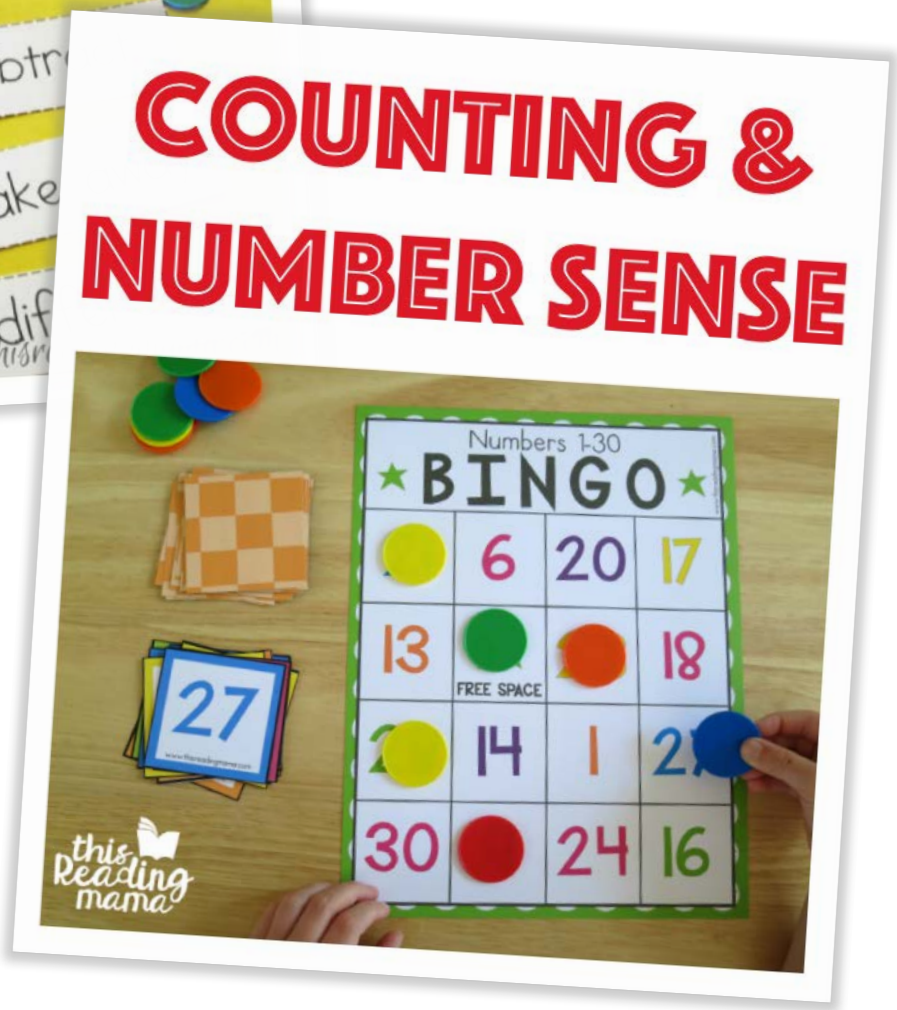


www.thisreadingmama.com

# Adding 100

Rewrite the addition problems to add one hundred. Once you're finished, answer the "Think & Share." (Use base ten blocks if needed.)

125 + 100 =

| | H | T | O |
|---|---|---|---|
| | 1 | 2 | 5 |
| + | 1 | 0 | 0 |
| | 2 | 2 | 5 |

273 + 100 =

| | H | T | O |
|---|---|---|---|
| | | | |
| + | | | |
| | | | |

550 + 100 =

| | H | T | O |
|---|---|---|---|
| | | | |
| + | | | |
| | | | |

683 + 100 =

| | H | T | O |
|---|---|---|---|
| | | | |
| + | | | |
| | | | |

196 + 100 =

| | H | T | O |
|---|---|---|---|
| | | | |
| + | | | |
| | | | |

32 + 100 =

| | H | T | O |
|---|---|---|---|
| | | | |
| + | | | |
| | | | |

704 + 100 =

| | H | T | O |
|---|---|---|---|
| | | | |
| + | | | |
| | | | |

459 + 100 =

| | H | T | O |
|---|---|---|---|
| | | | |
| + | | | |
| | | | |

844 + 100 =

| | H | T | O |
|---|---|---|---|
| | | | |
| + | | | |
| | | | |

www.thisreadingmama.com

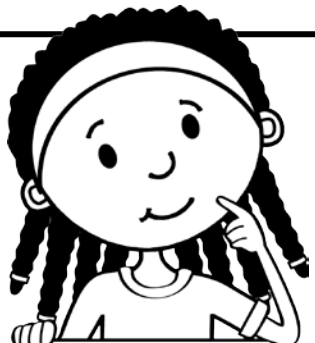

**Think & Share:**

How does the number change when you add 100 to it? Which digit changes? Why is that?

# Adding 100

Rewrite the addition problems to add one hundred. Once you're finished, answer the "Think & Share." (Use base ten blocks if needed.)

453 + 100 =

| | H | T | O |
|---|---|---|---|
| | 4 | 5 | 3 |
| + | 1 | 0 | 0 |
| | 5 | 5 | 3 |

89 + 100 =

| | H | T | O |
|---|---|---|---|
| | | | |
| + | | | |
| | | | |

364 + 100 =

| | H | T | O |
|---|---|---|---|
| | | | |
| + | | | |
| | | | |

210 + 100 =

| | H | T | O |
|---|---|---|---|
| | | | |
| + | | | |
| | | | |

15 + 100 =

| | H | T | O |
|---|---|---|---|
| | | | |
| + | | | |
| | | | |

192 + 100 =

| | H | T | O |
|---|---|---|---|
| | | | |
| + | | | |
| | | | |

705 + 100 =

| | H | T | O |
|---|---|---|---|
| | | | |
| + | | | |
| | | | |

71 + 100 =

| | H | T | O |
|---|---|---|---|
| | | | |
| + | | | |
| | | | |

593 + 100 =

| | H | T | O |
|---|---|---|---|
| | | | |
| + | | | |
| | | | |

www.thisreadingmama.com

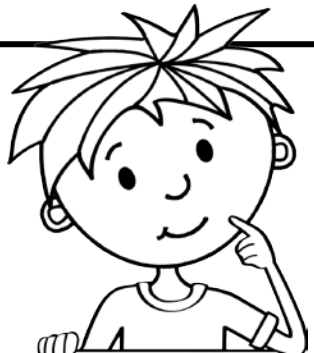

**Think & Share:**

How does the number change when you add 100 to it? Which digit changes? Why is that?

# Subtracting 100

Rewrite the problems to subtract one hundred. Once you're finished, answer the "Think & Share." (Use base ten blocks if needed.)

813 - 10 =

| | H | T | O |
|---|---|---|---|
| | 8 | 1 | 3 |
| - | 1 | 0 | 0 |
| | 7 | 1 | 3 |

286 - 100 =

| | H | T | O |
|---|---|---|---|
| | | | |
| - | | | |
| | | | |

450 - 100 =

| | H | T | O |
|---|---|---|---|
| | | | |
| - | | | |
| | | | |

674 - 100 =

| | H | T | O |
|---|---|---|---|
| | | | |
| - | | | |
| | | | |

152 - 100 =

| | H | T | O |
|---|---|---|---|
| | | | |
| - | | | |
| | | | |

362 - 100 =

| | H | T | O |
|---|---|---|---|
| | | | |
| - | | | |
| | | | |

543 - 100 =

| | H | T | O |
|---|---|---|---|
| | | | |
| - | | | |
| | | | |

740 - 100 =

| | H | T | O |
|---|---|---|---|
| | | | |
| - | | | |
| | | | |

125 - 100 =

| | H | T | O |
|---|---|---|---|
| | | | |
| - | | | |
| | | | |

www.thisreadingmama.com

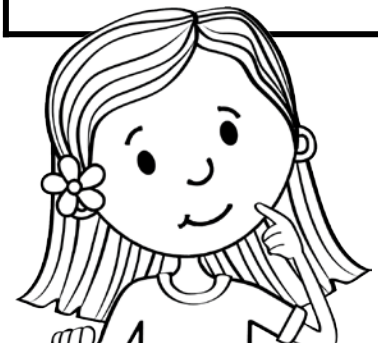

**Think & Share:**

How does the number change when you subtract 100 from it? Which digit changes? Why is that?

# Subtracting 100

Rewrite the problems to subtract one hundred. Once you're finished, answer the "Think & Share." (Use base ten blocks if needed.)

738 - 10 =

| | H | T | O |
|---|---|---|---|
| | 7 | 3 | 8 |
| - | 1 | 0 | 0 |
| | 6 | 3 | 8 |

132 - 100 =

| | H | T | O |
|---|---|---|---|
| | | | |
| - | | | |
| | | | |

356 - 100 =

| | H | T | O |
|---|---|---|---|
| | | | |
| - | | | |
| | | | |

234 - 100 =

| | H | T | O |
|---|---|---|---|
| | | | |
| - | | | |
| | | | |

905 - 100 =

| | H | T | O |
|---|---|---|---|
| | | | |
| - | | | |
| | | | |

660 - 100 =

| | H | T | O |
|---|---|---|---|
| | | | |
| - | | | |
| | | | |

888 - 100 =

| | H | T | O |
|---|---|---|---|
| | | | |
| - | | | |
| | | | |

115 - 100 =

| | H | T | O |
|---|---|---|---|
| | | | |
| - | | | |
| | | | |

304 - 100 =

| | H | T | O |
|---|---|---|---|
| | | | |
| - | | | |
| | | | |

www.thisreadingmama.com

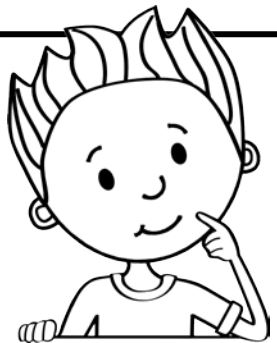

**Think & Share:**

How does the number change when you subtract 100 from it? Which digit changes? Why is that?

# Adding & Subtracting 100

Rewrite the problems to add or subtract one hundred. Once you're finished, answer the "Think & Share." (Use base ten blocks if needed.)

640 + 100 =

| H | T | O |
|---|---|---|
| + | | |
| | | |

585 - 100 =

| H | T | O |
|---|---|---|
| - | | |
| | | |

297 + 100 =

| H | T | O |
|---|---|---|
| + | | |
| | | |

932 - 100 =

| H | T | O |
|---|---|---|
| - | | |
| | | |

251 + 100 =

| H | T | O |
|---|---|---|
| + | | |
| | | |

320 - 100 =

| H | T | O |
|---|---|---|
| - | | |
| | | |

507 - 100 =

| H | T | O |
|---|---|---|
| - | | |
| | | |

724 - 100 =

| H | T | O |
|---|---|---|
| - | | |
| | | |

190 + 100 =

| H | T | O |
|---|---|---|
| + | | |
| | | |

www.thisreadingmama.com

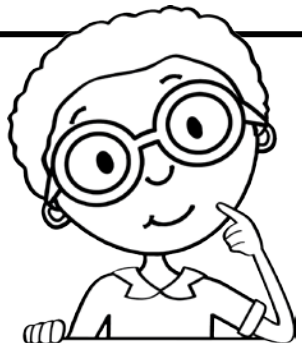

**Think & Share:**

How does the number change when you add 100 to or subtract 100 from a number? Which digit changes? Why is that?

# Adding & Subtracting 100

Rewrite the problems to add or subtract one hundred. Once you're finished, answer the "Think & Share." (Use base ten blocks if needed.)

| | | |
|---|---|---|
| 109 - 100 = | 123 + 100 = | 692 - 100 = |
| 726 - 100 = | 413 + 100 = | 518 + 100 = |
| 830 + 100 = | 455 - 100 = | 563 + 100 = |

www.thisreadingmama.com

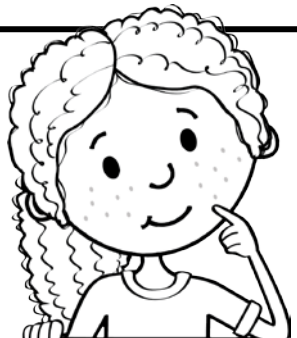

**Think & Share:**

How does the number change when you add 100 to or subtract 100 from a number? Which digit changes? Why is that?

# Let's Connect!

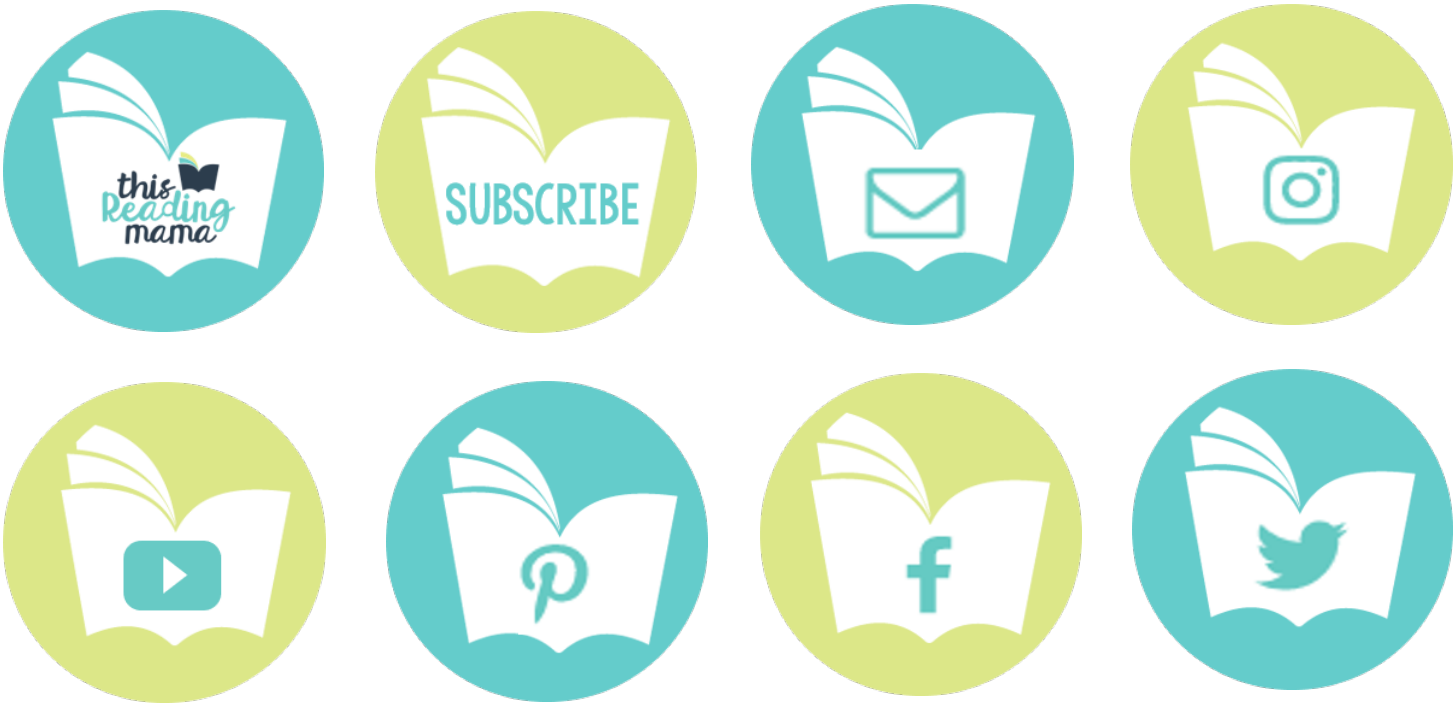


# Clip art & fonts by:

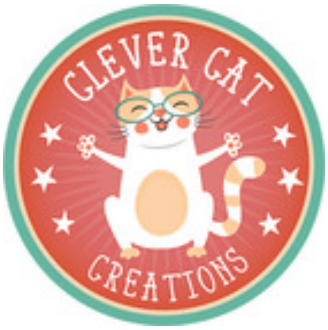


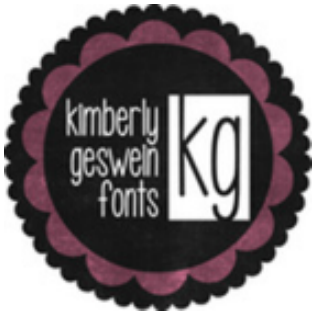


www.thisreadingmama.com